Chapter 17 Addition Stories

Lesson 1 Writing Addition Sentences and Representing Addition Stories

Count and write.

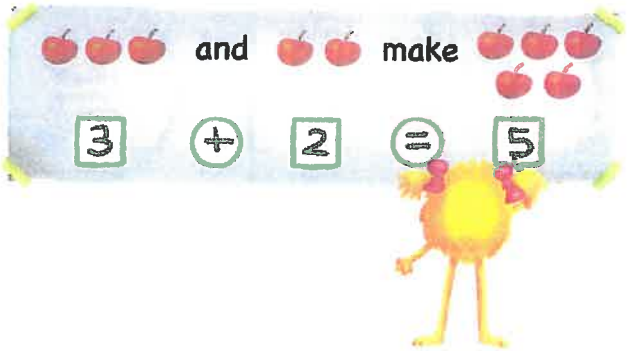

1

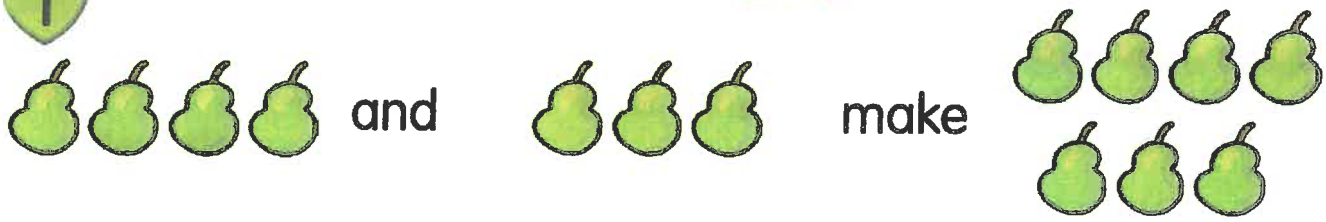

4 + 3 = ☐

2

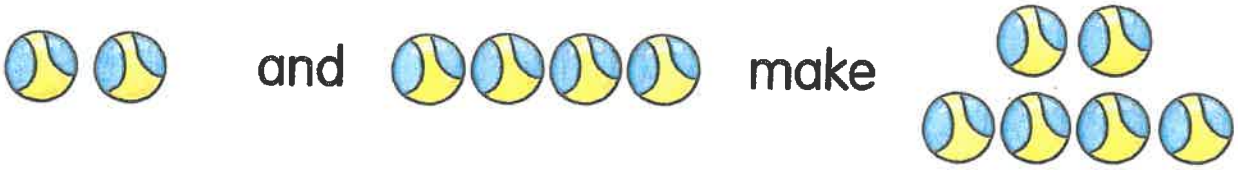

2 + ☐ = ☐

Count and write.

3

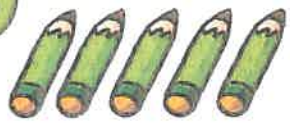 and 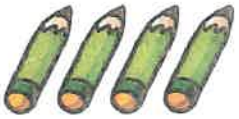 make 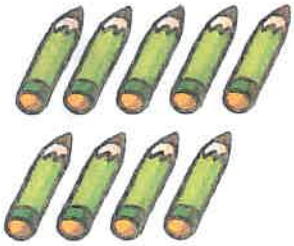

☐ + ☐ = ☐

4

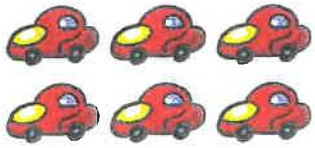 and 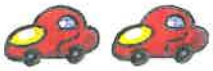 make 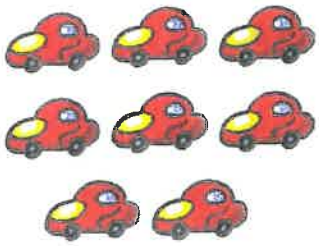

☐ ○ ☐ ○ ☐

5

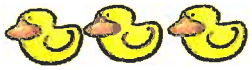 and 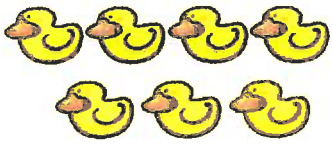 make 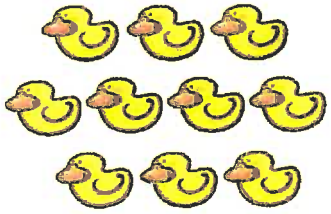

☐ ○ ☐ ○ ☐

Count and write.

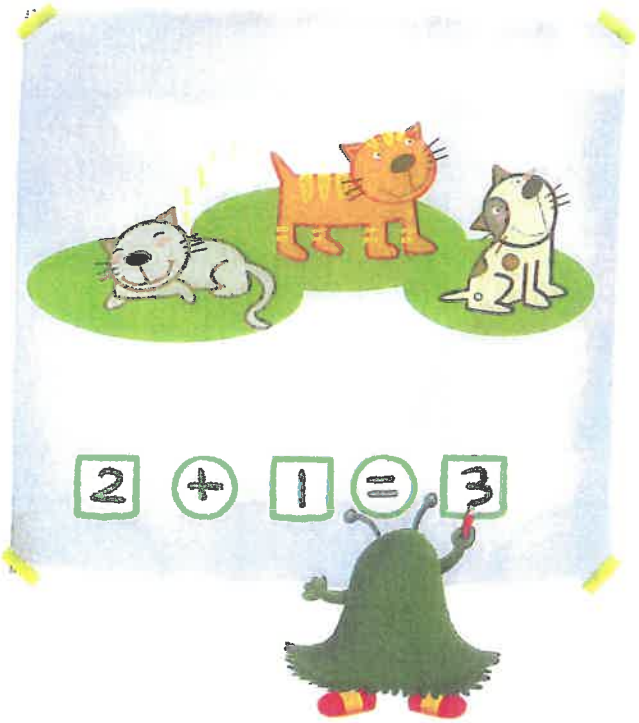

1

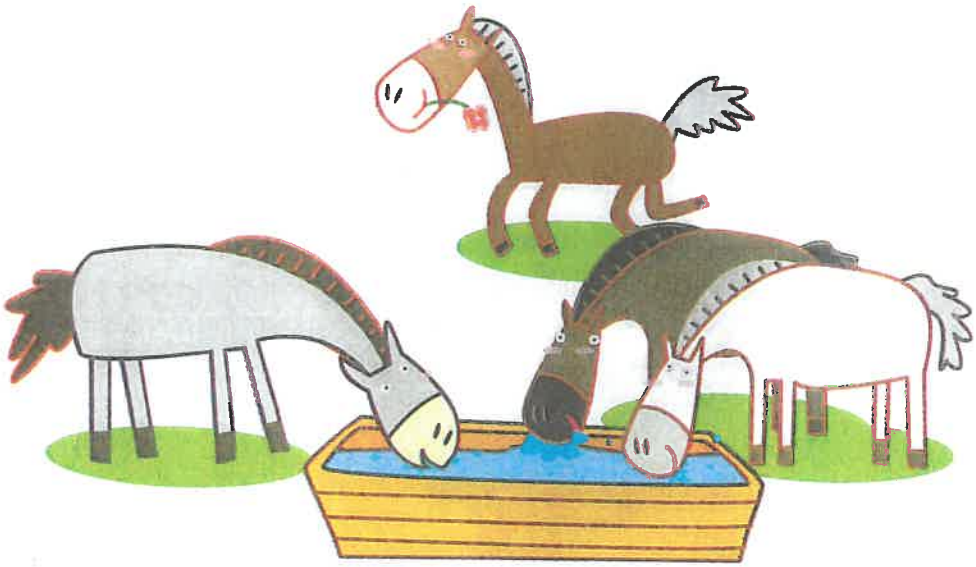

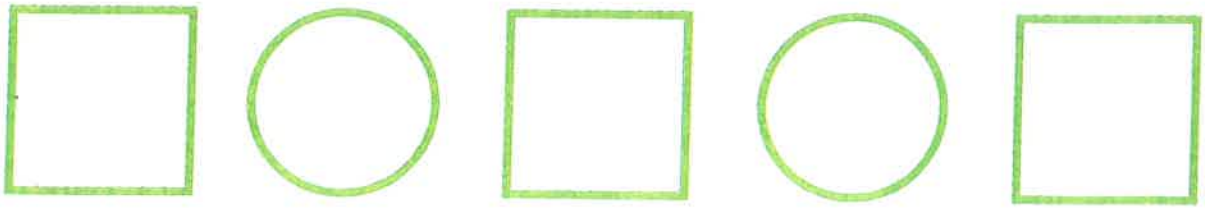

Count and write.

2

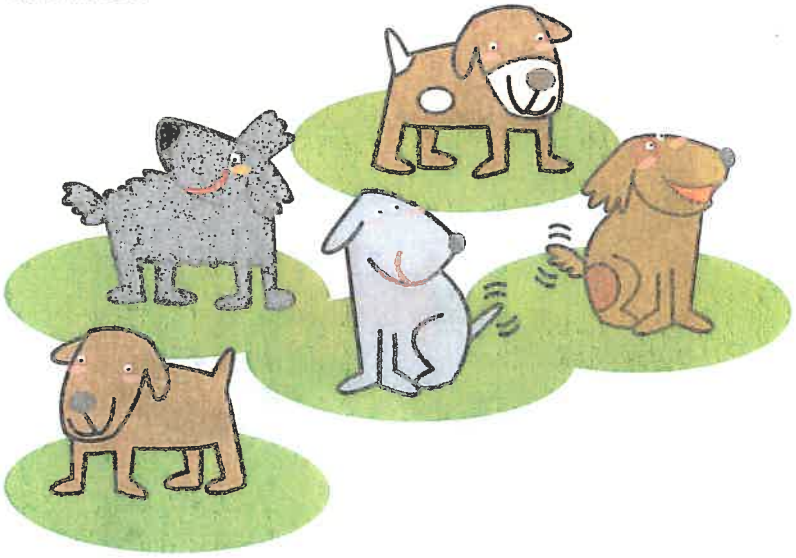

3

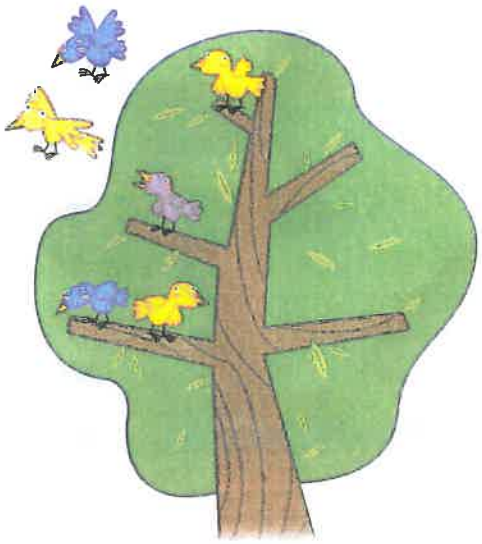

4

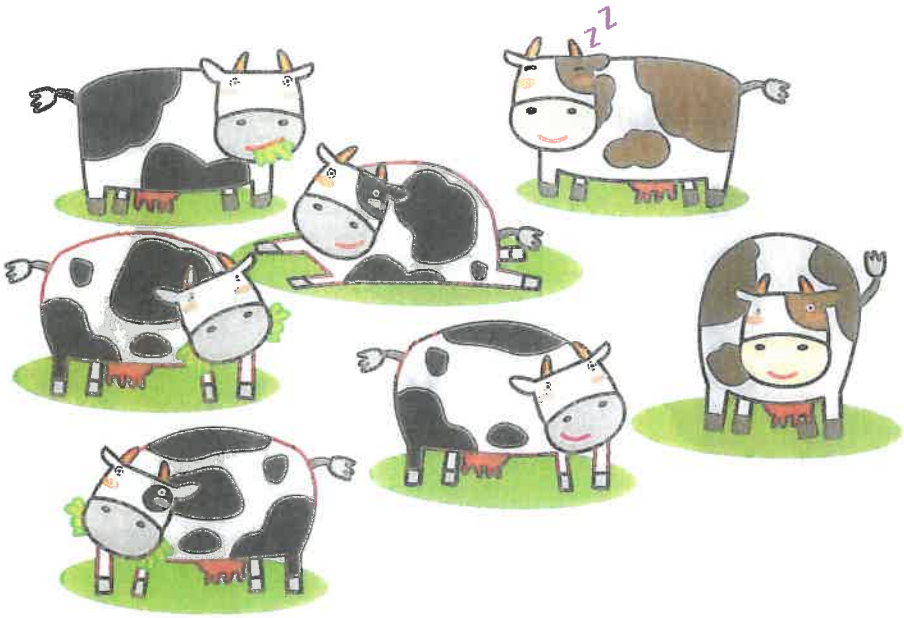

5

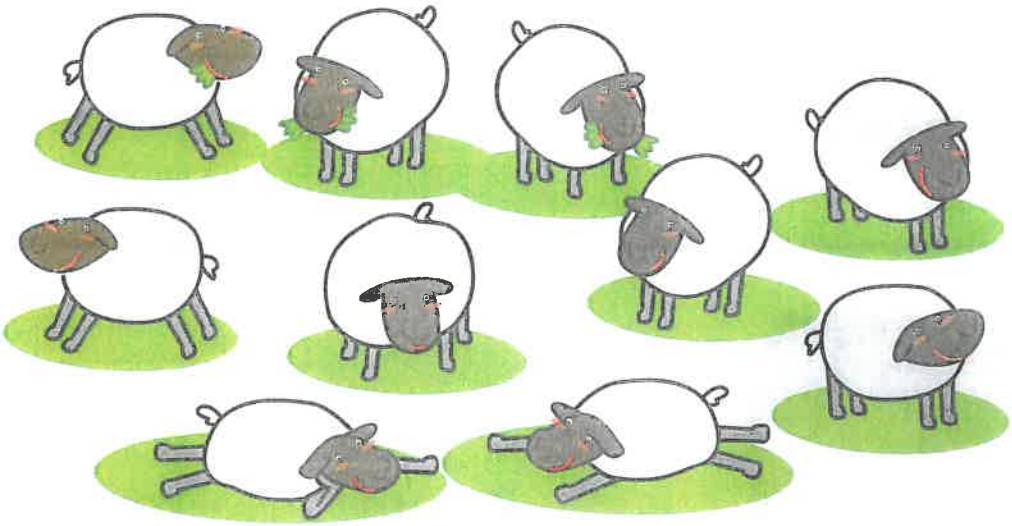

Lesson 2 **Addition Facts to 5**

Fill in the missing numbers.

1

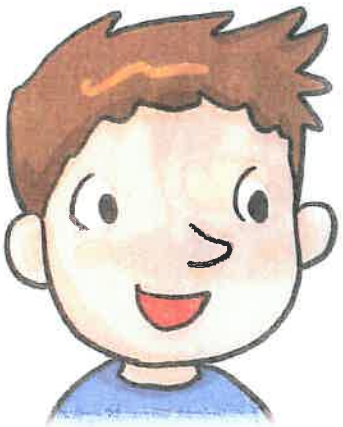

0 and ☐ make 5.

2

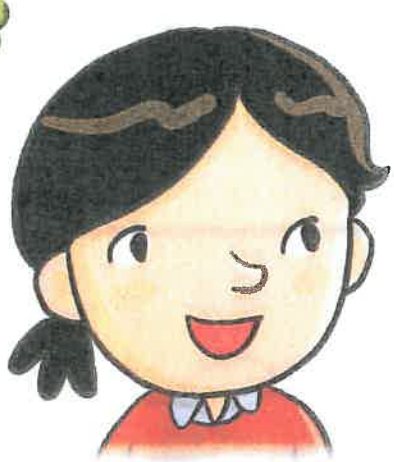

1 and ☐ make 5.

3

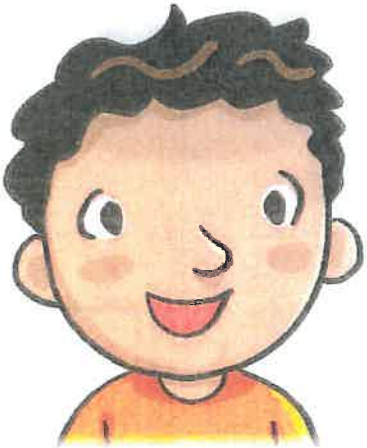

2 and ☐ make 5.

4

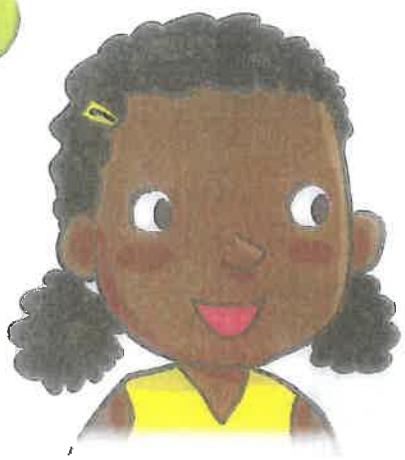

3 and ☐ make 5.

5

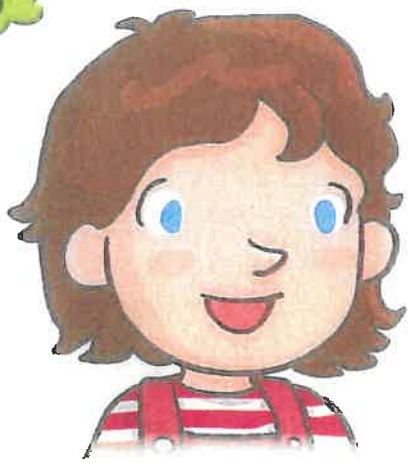

4 and ☐ make 5.

6

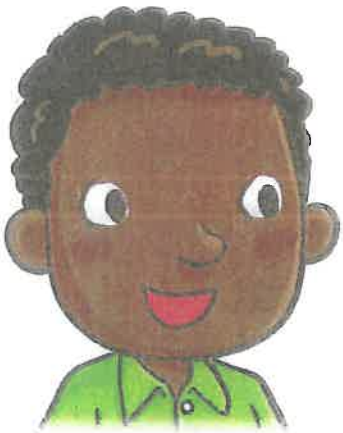

5 and ☐ make 5.

Chapter 18

Subtraction Stories

Lesson 1 Writing Subtraction Sentences and Representing Subtraction Stories

Count and write.

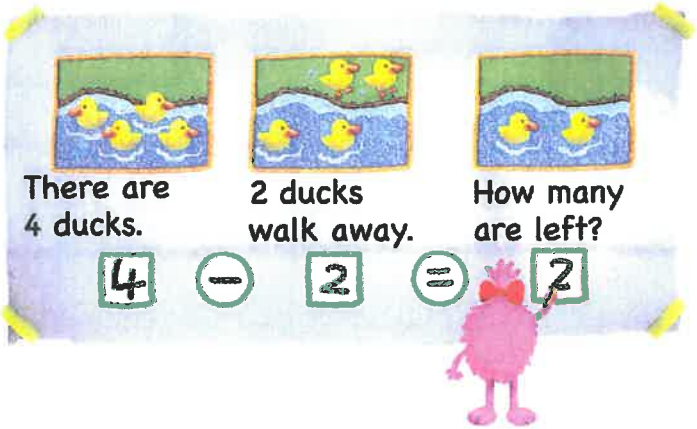

1

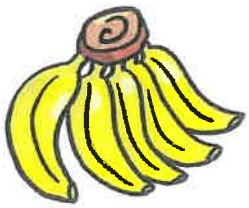

There are 5 bananas.

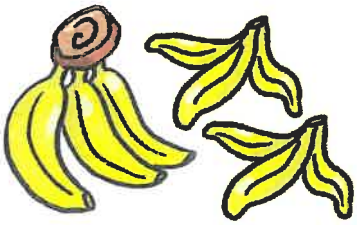

2 bananas are eaten.

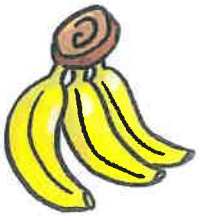

How many are left?

5 − 2 = ☐

2

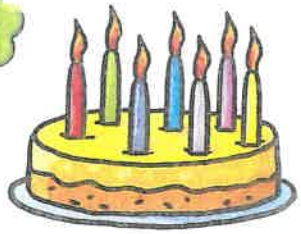

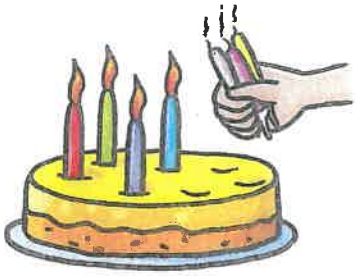

There are
7 candles.

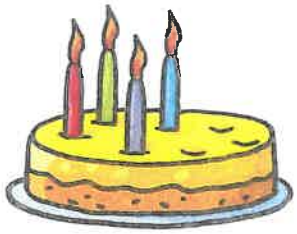

Take away
3 candles.

How many
are left?

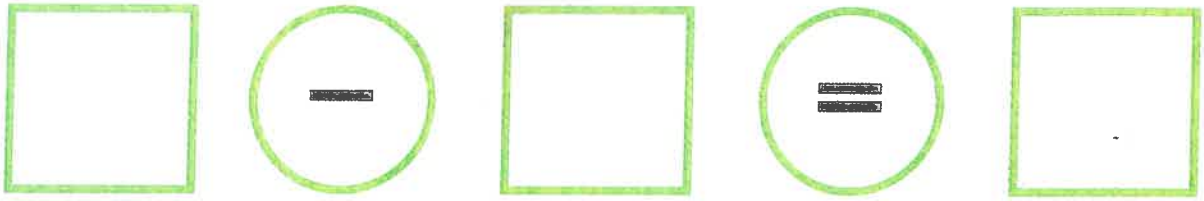

3

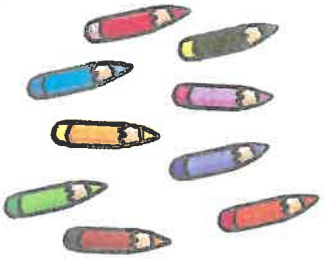

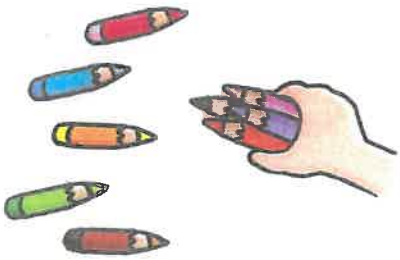

There are
9 pencils.

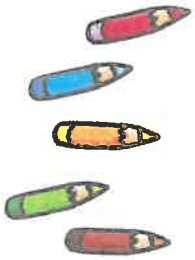

Take away
4 pencils.

How many
are left?

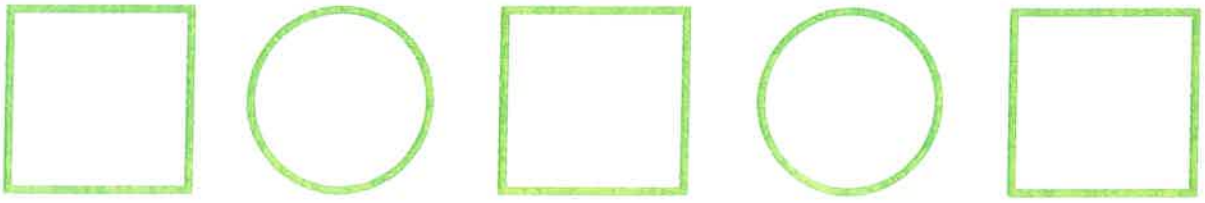

Count and write.

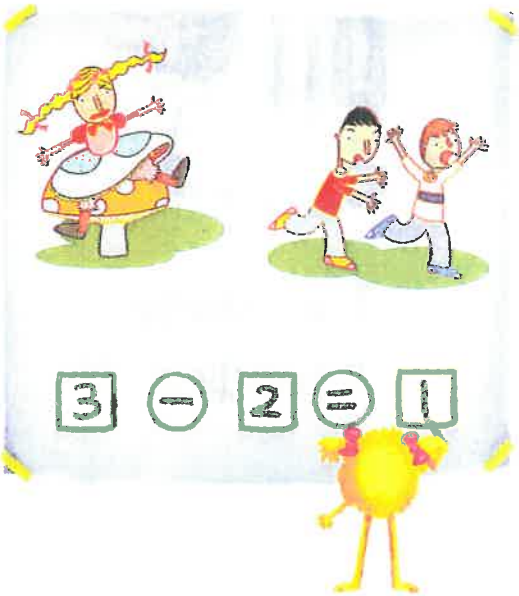

1

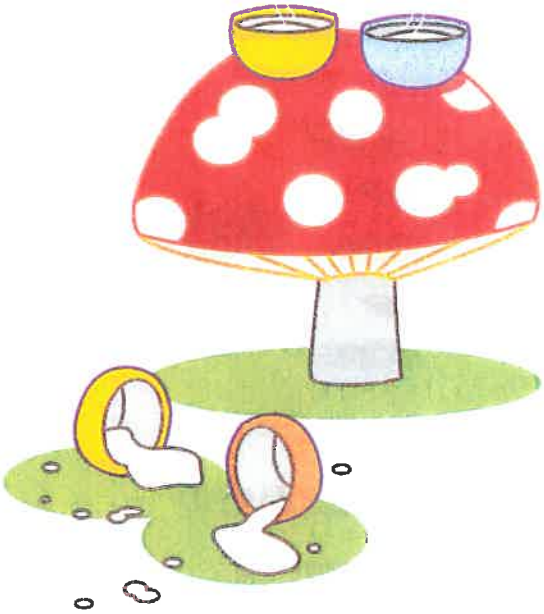

2

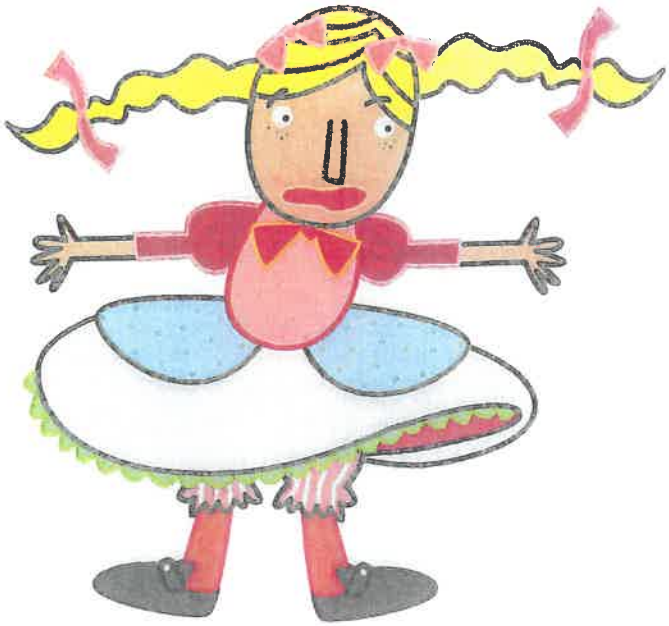

3

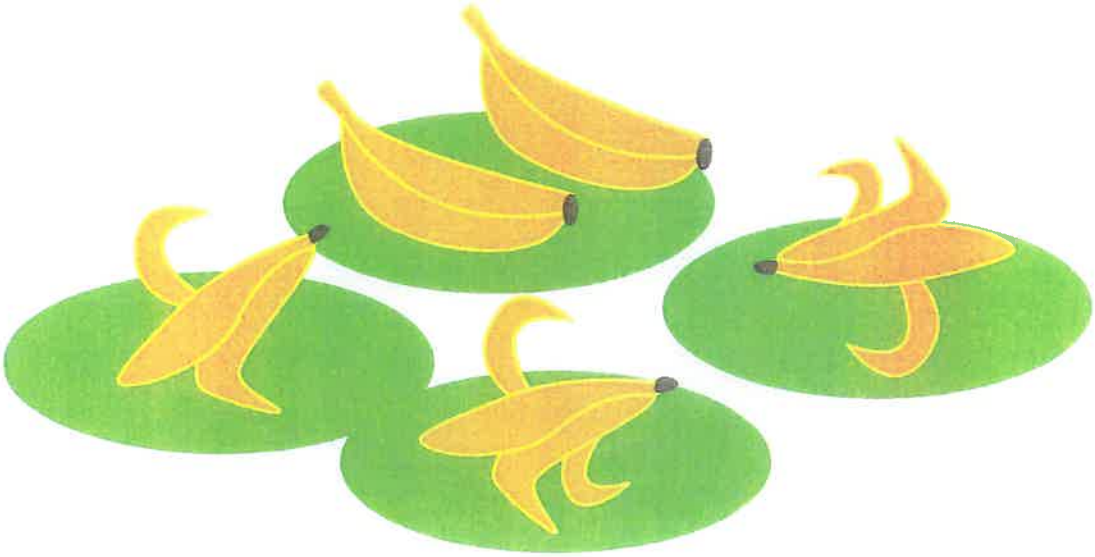

Count and write.

4

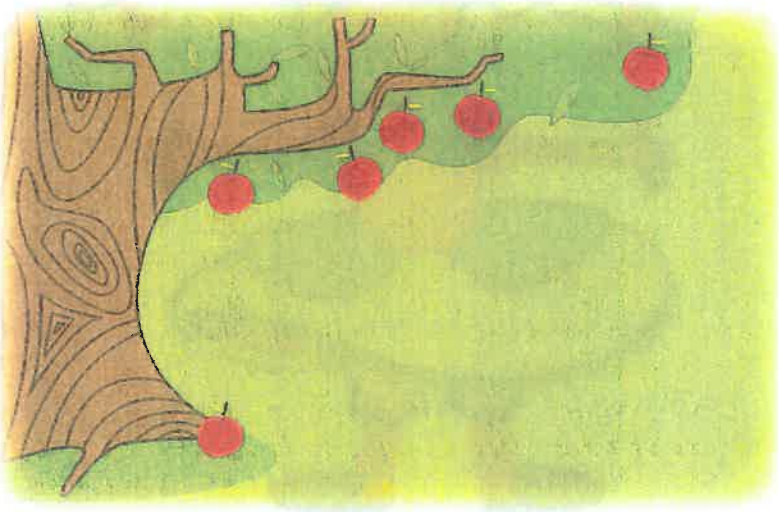

5

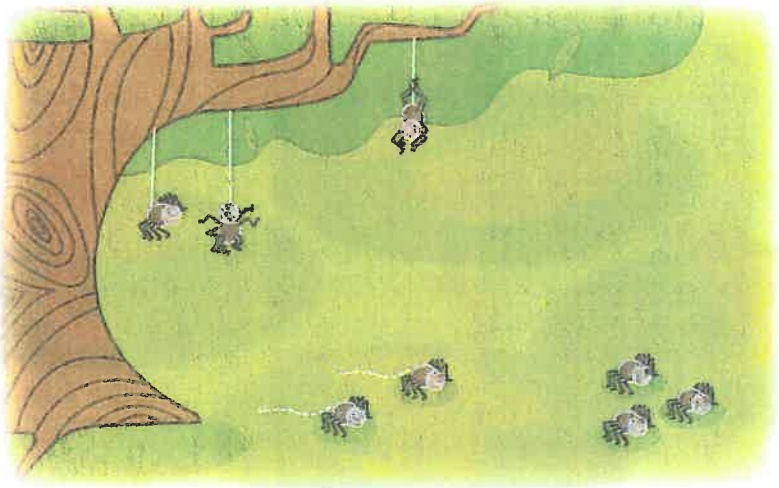

Lesson 2 Comparing Sets

How many more? Circle. Write the number sentence.

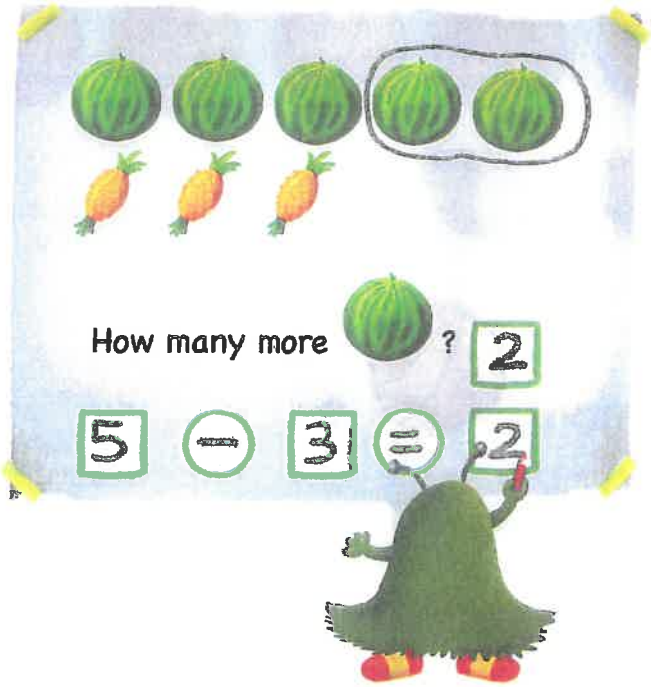

1

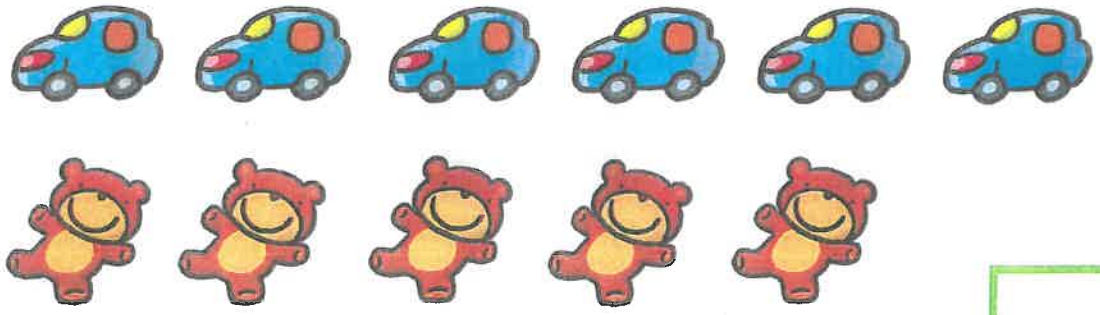

How many more 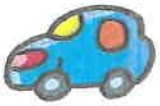 ?

6 − 5 =

How many more? Circle. Write the number sentence.

2

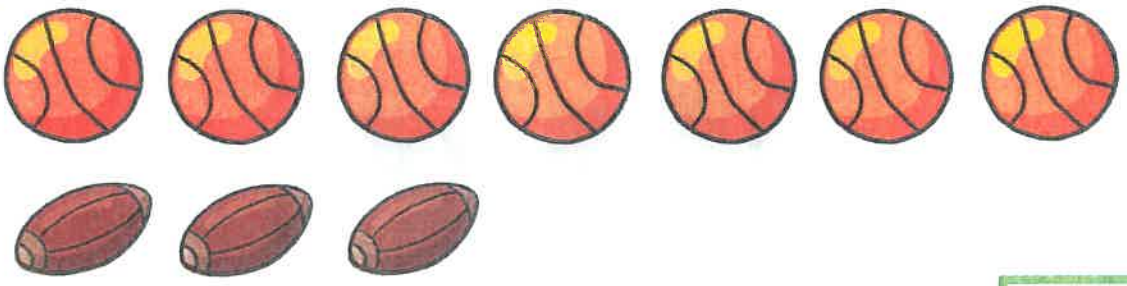

How many more ?

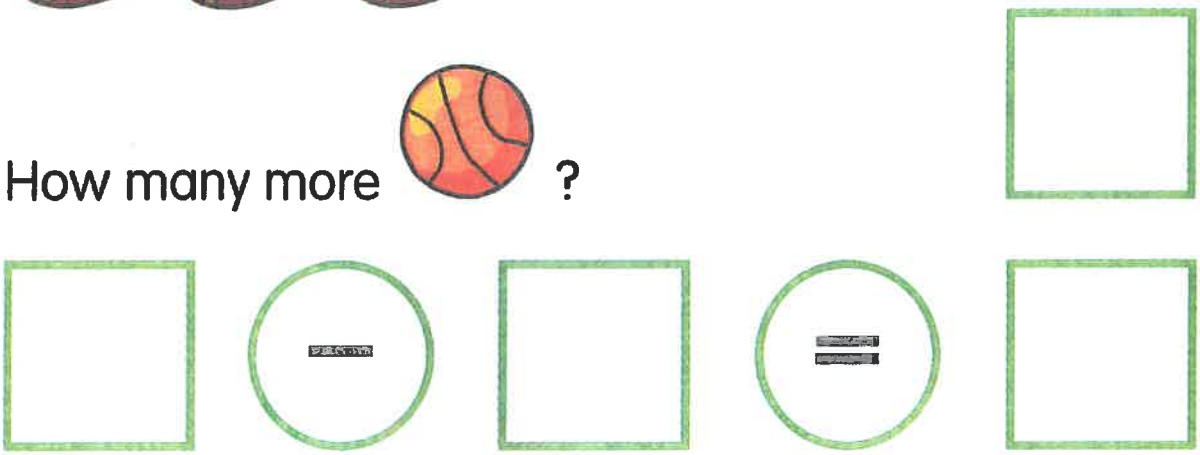

3

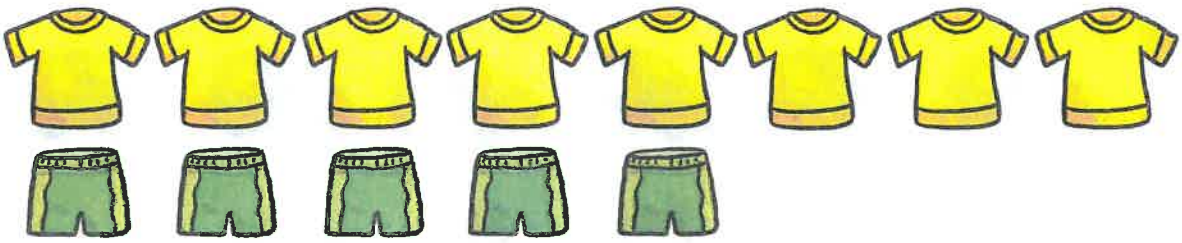

How many more ?

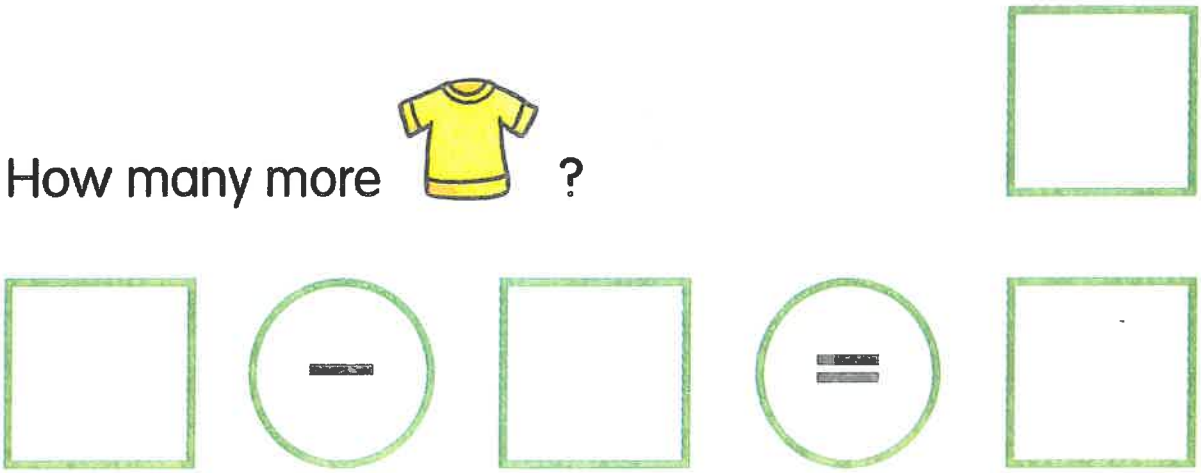

4

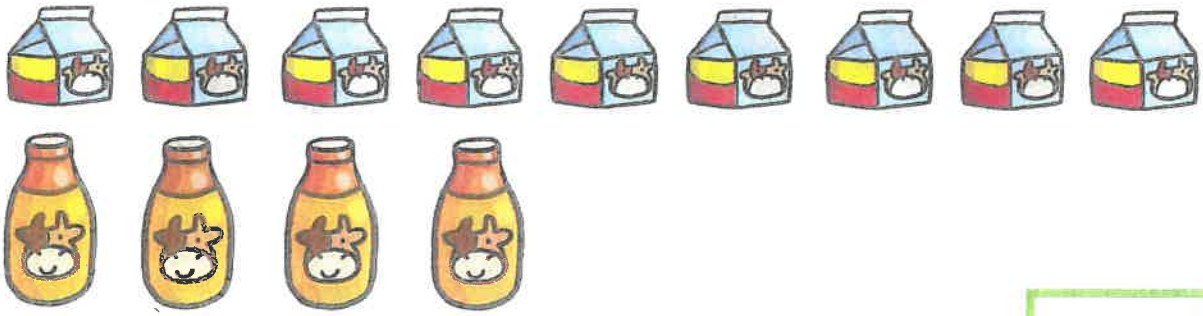

How many more 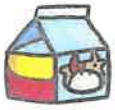 ?

5

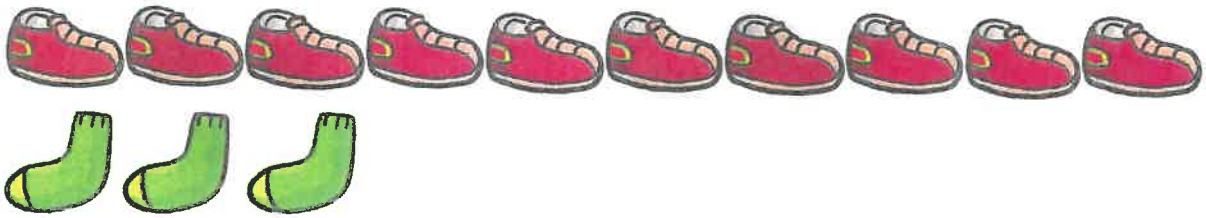

How many more 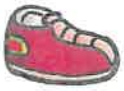 ?

How many more? Write the number sentence.

1

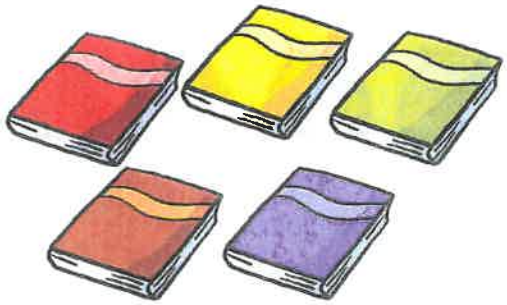

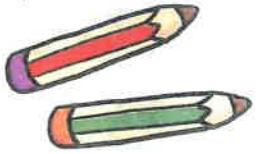

There are ☐ more 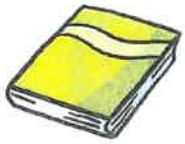 .

2

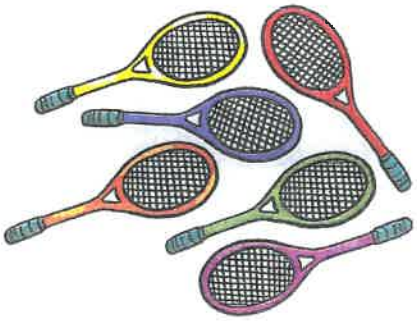

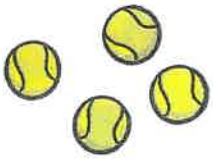

There are ☐ more 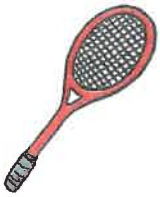 .

3

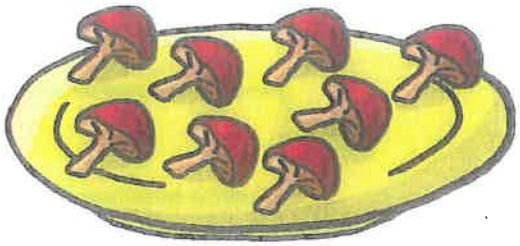

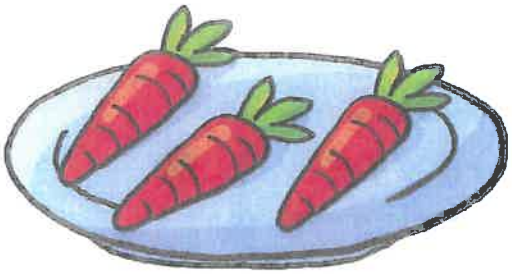

☐ − ☐ = ☐

There are ☐ more 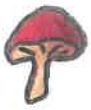 .

4

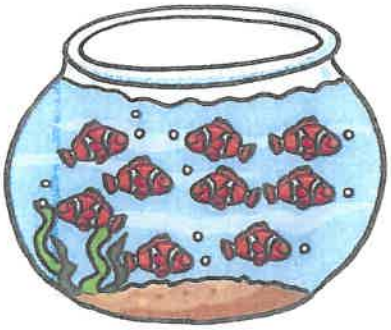

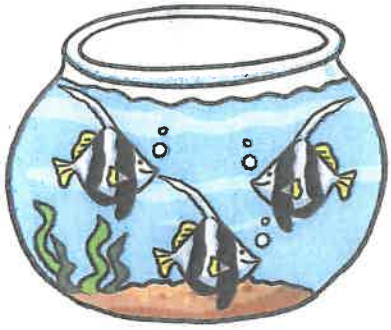

☐ − ☐ = ☐

There are ☐ more 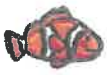 .

Lesson 3 **Subtraction Facts to 5**

Match.

3 - 1 =	●	●	0
2 - 1 =	●	●	1
4 - 3 =	●	●	2
5 - 0 =	●	●	3
1 - 1 =	●	●	4
4 - 0 =	●	●	5

Complete the number sentence.

1

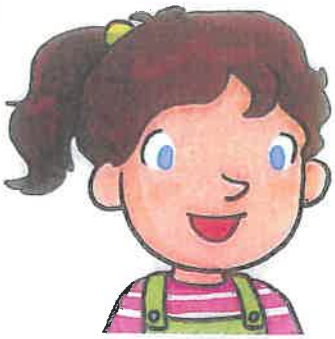

5 - 4 = ____

2

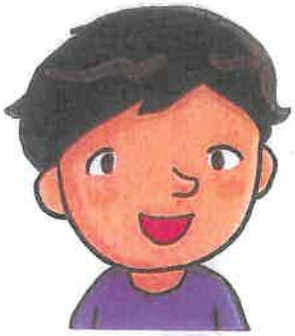

3 - 3 = ____

3

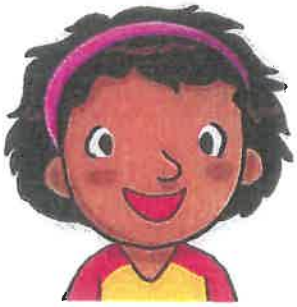

4 - 2 = ____

4

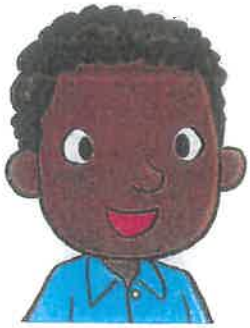

1 - 0 = ____